Can you spot a cancer mutation?

Below are traces of sequenced DNA displaying different regions of the *KRAS* gene. DNA sequence from a healthy cell is shown above that of a tumour cell. Using the key provided, write out the DNA sequence for each trace. Compare the healthy and tumour sequences. If you find a difference, circle the letter(s) that have changed and complete the table below using the banner and codon wheel provided.

Key

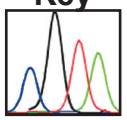

C - Cytosine
G - Guanine
T - Thymine
A - Adenine

Healthy cell DNA

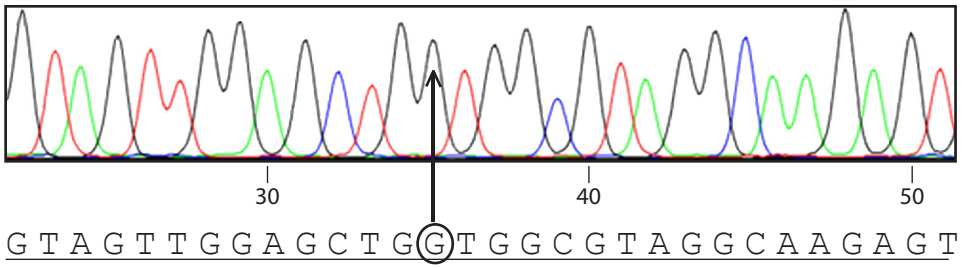

Tumour cell DNA

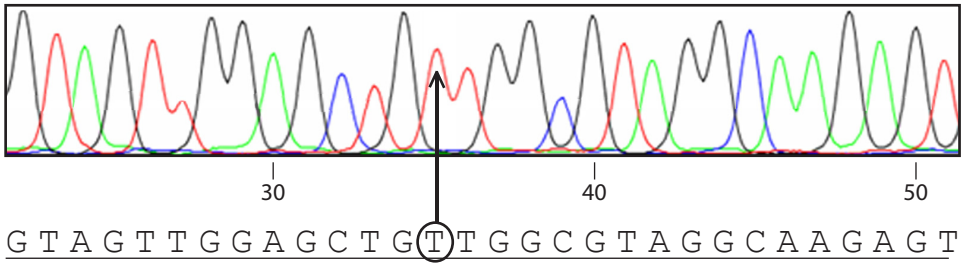

Amino Acid Number	Healthy DNA Sequence	Tumour DNA Sequence	Healthy Amino acid	Tumour Amino Acid
12	GGT	GTT	Glycine (G)	Valine (V)

Healthy cell DNA

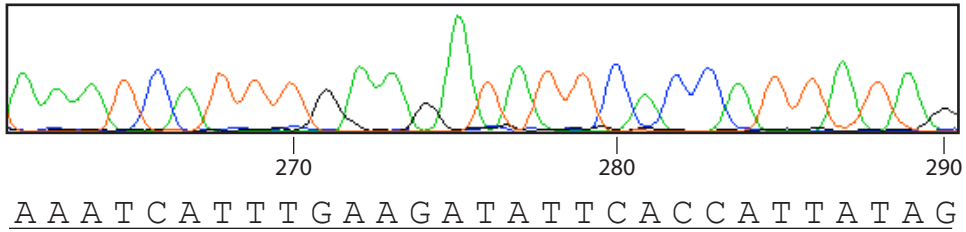

Tumour cell DNA

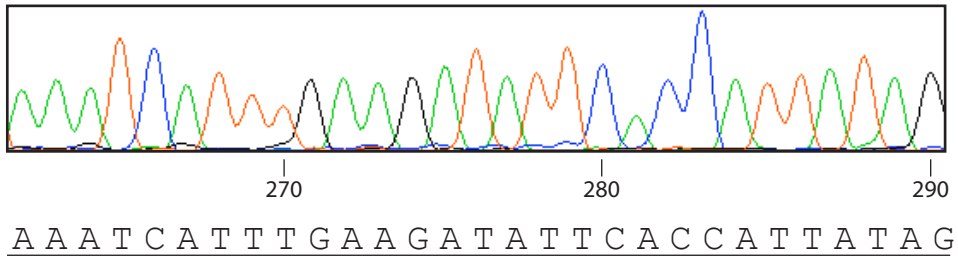

Amino Acid Number	Healthy DNA Sequence	Tumour DNA Sequence	Healthy Amino acid	Tumour Amino Acid
N/A				

(cc) BY-NC-ND

wellcome trust sanger institute

Can you spot a cancer mutation?

Below are traces of sequenced DNA displaying different regions of the *KRAS* gene. DNA sequence from a healthy cell is shown above that of a tumour cell. Using the key provided, write out the DNA sequence for each trace. Compare the healthy and tumour sequences. If you find a difference, circle the letter(s) that have changed and complete the table below using the banner and codon wheel provided.

Key

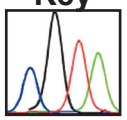

C - Cytosine
G - Guanine
T - Thymine
A - Adenine

Healthy cell DNA

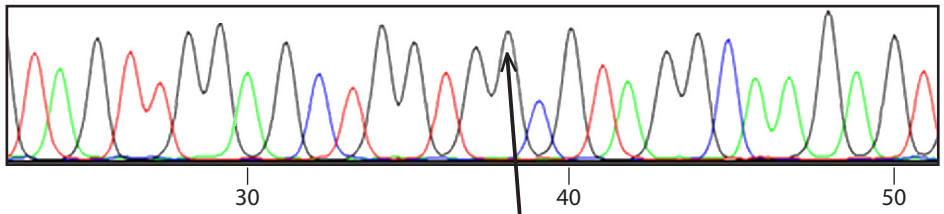

G T A G T T G G A G C T G G T G G C G T A G G C A A G A G T

Tumour cell DNA

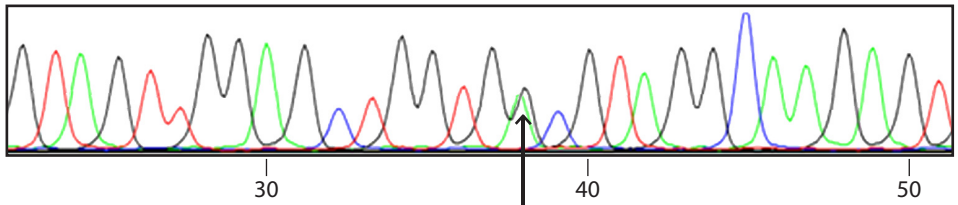

G T A G T T G G A G C T G G T G G/A C G T A G G C A A G A G T

Amino Acid Number	Healthy DNA Sequence	Tumour DNA Sequence	Healthy Amino acid	Tumour Amino Acid
13	GGC	GAC	Glycine (G)	Aspartic Acid (D)

Healthy cell DNA

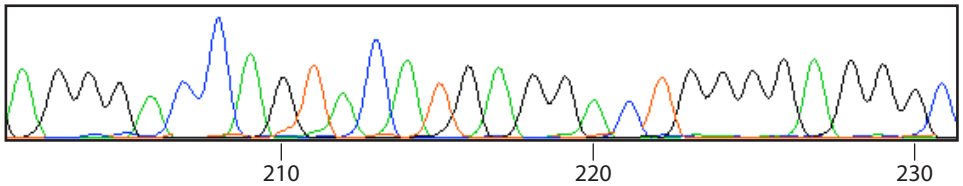

A G G G A C C A G T A C A T G A G G A C T G G G G A G G G C

Tumour cell DNA

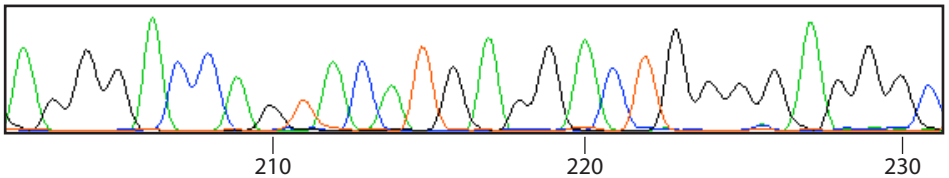

A G G G A C C A G T A C A T G A G G A C T G G G G A G G G C

Amino Acid Number	Healthy DNA Sequence	Tumour DNA Sequence	Healthy Amino acid	Tumour Amino Acid
N/A				

2/11
(cc) BY-NC-ND

2/11
wellcome trust sanger institute

Can you spot a cancer mutation?

Below are traces of sequenced DNA displaying different regions of the *KRAS* gene. DNA sequence from a healthy cell is shown above that of a tumour cell. Using the key provided, write out the DNA sequence for each trace. Compare the healthy and tumour sequences. If you find a difference, circle the letter(s) that have changed and complete the table below using the banner and codon wheel provided.

Key

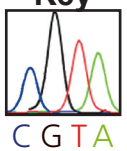

C - Cytosine
G - Guanine
T - Thymine
A - Adenine

Healthy cell DNA

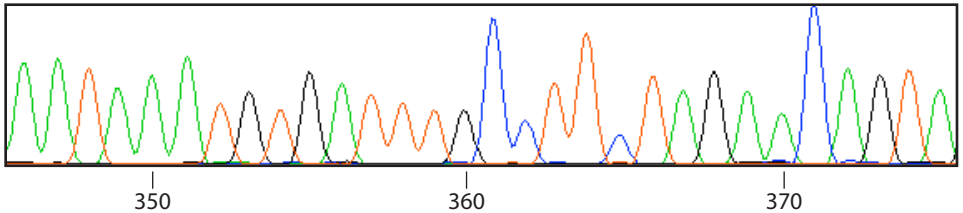

A A T A A A T G T G A T T T G C C T T C T A G A A C A G T A

Tumour cell DNA

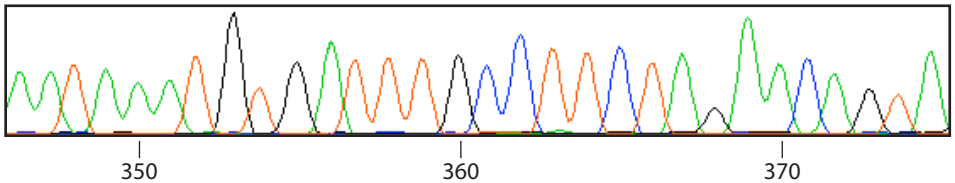

A A T A A A T G T G A T T T G C C T T C T A G A A C A G T A

Amino Acid Number	Healthy DNA Sequence	Tumour DNA Sequence	Healthy Amino acid	Tumour Amino Acid
N/A				

Healthy cell DNA

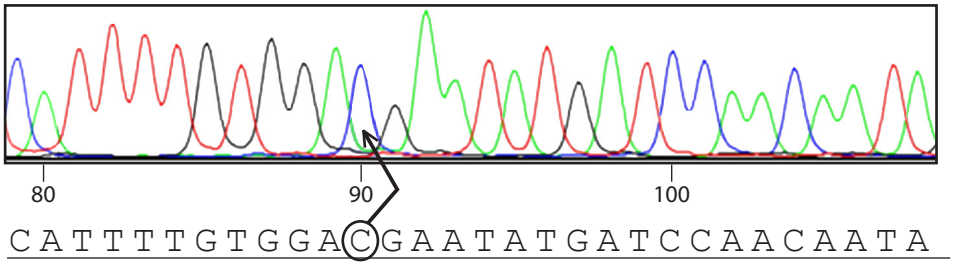

C A T T T T G T G G A C G A A T A T G A T C C A A C A A T A

Tumour cell DNA

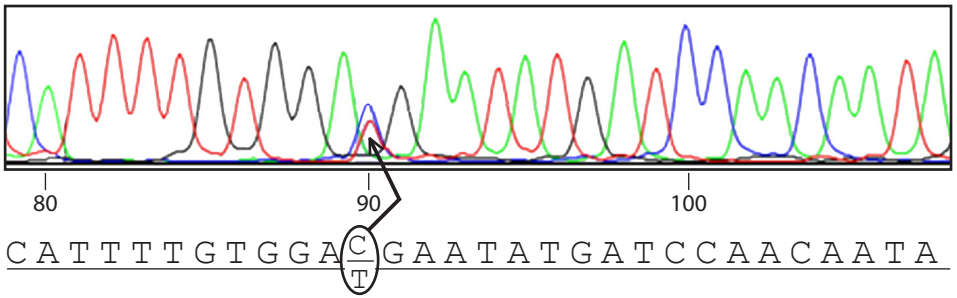

C A T T T T G T G G A C/T G A A T A T G A T C C A A C A A T A

Amino Acid Number	Healthy DNA Sequence	Tumour DNA Sequence	Healthy Amino acid	Tumour Amino Acid
30	GAC	GAT	Aspartic Acid (D)	Aspartic Acid (D)

(cc) BY-NC-ND

wellcome trust sanger institute

Can you spot a cancer mutation?

Below are traces of sequenced DNA displaying different regions of the *KRAS* gene. DNA sequence from a healthy cell is shown above that of a tumour cell. Using the key provided, write out the DNA sequence for each trace. Compare the healthy and tumour sequences. If you find a difference, circle the letter(s) that have changed and complete the table below using the banner and codon wheel provided.

Key

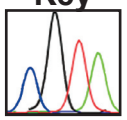

C - Cytosine
G - Guanine
T - Thymine
A - Adenine

Healthy cell DNA

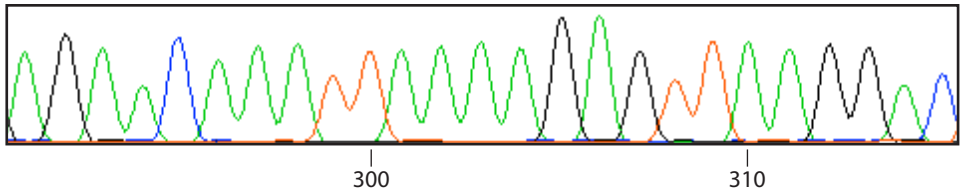

A G A A C A A A T T A A A A G A G T T A A G G A C

Tumour cell DNA

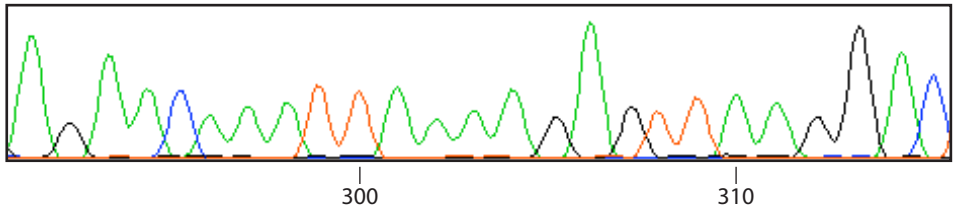

A G A A C A A A T T A A A A G A G T T A A G G A C

Amino Acid Number	Healthy DNA Sequence	Tumour DNA Sequence	Healthy Amino acid	Tumour Amino Acid
N/A				

Healthy cell DNA

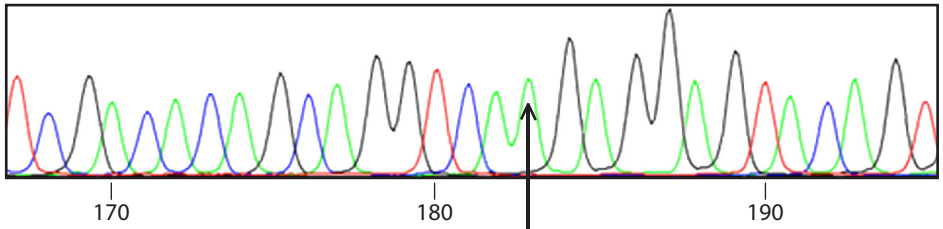

T C G A C A C A G C A G G T C A A G A G G A G T A C A G T

Tumour cell DNA

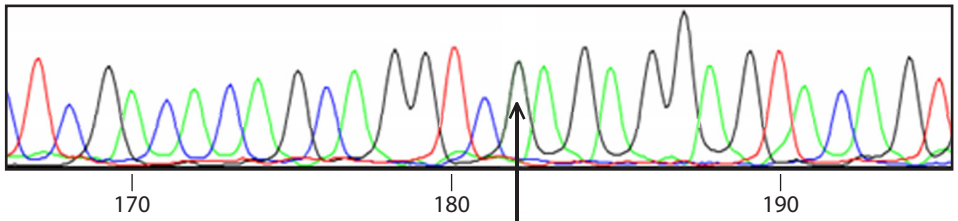

T C G A C A C A G C A G G T C G A G A G G A G T A C A G T

Amino Acid Number	Healthy DNA Sequence	Tumour DNA Sequence	Healthy Amino acid	Tumour Amino Acid
61	CAA	CGA	Glutamine (Q)	Arginine (R)

(cc) BY-NC-ND

wellcome trust sanger institute

Can you spot a cancer mutation?

Below are traces of sequenced DNA displaying different regions of the *KRAS* gene. DNA sequence from a healthy cell is shown above that of a tumour cell. Using the key provided, write out the DNA sequence for each trace. Compare the healthy and tumour sequences. If you find a difference, circle the letter(s) that have changed and complete the table below using the banner and codon wheel provided.

Key

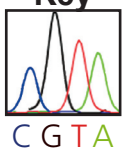

C - Cytosine
G - Guanine
T - Thymine
A - Adenine

Healthy cell DNA

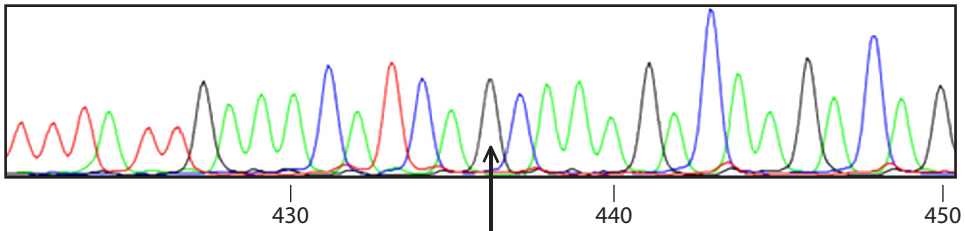

T T T A T T G A A A C A T C A G C A A A G A C A A G A C A G

Tumour cell DNA

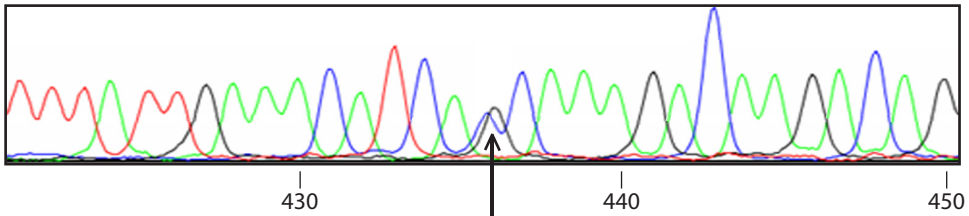

T T T A T T G A A A C A T C A C/G C A A A G A C A A G A C A G

Amino Acid Number	Healthy DNA Sequence	Tumour DNA Sequence	Healthy Amino acid	Tumour Amino Acid
146	GCA	CCA	Alanine (A)	Proline (P)

Healthy cell DNA

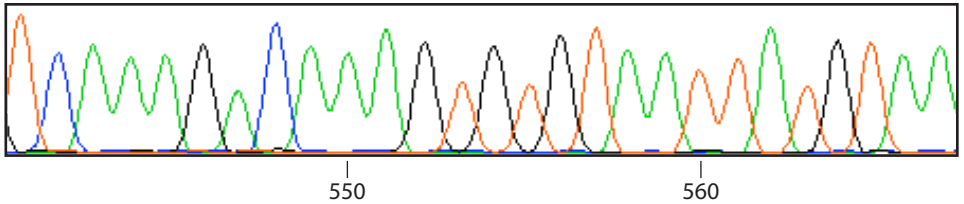

T C A A A G A C A A A G T G T G T A A T T A T G T A A

Tumour cell DNA

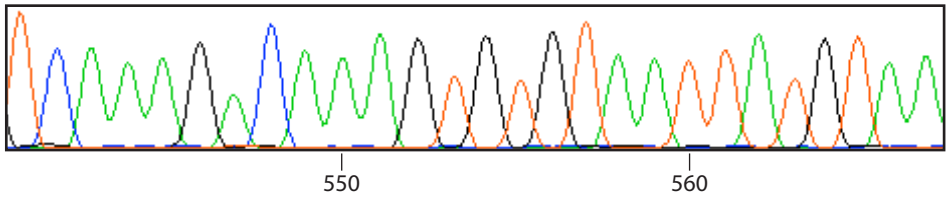

T C A A A G A C A A A G T G T G T A A T T A T G T A A

Amino Acid Number	Healthy DNA Sequence	Tumour DNA Sequence	Healthy Amino acid	Tumour Amino Acid
N/A				

(cc) BY-NC-ND

wellcome trust sanger institute
5/11

Can you spot a cancer mutation?

Below are traces of sequenced DNA displaying different regions of the *KRAS* gene. DNA sequence from a healthy cell is shown above that of a tumour cell. Using the key provided, write out the DNA sequence for each trace. Compare the healthy and tumour sequences. If you find a difference, circle the letter(s) that have changed and complete the table below using the banner and codon wheel provided.

Key

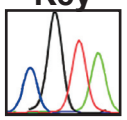

C - Cytosine
G - Guanine
T - Thymine
A - Adenine

Healthy cell DNA

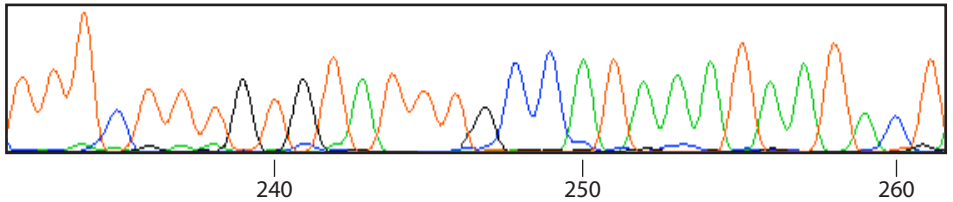

T T T C T T T G T G T A T T T G C C A T A A A T A A T A C T

Tumour cell DNA

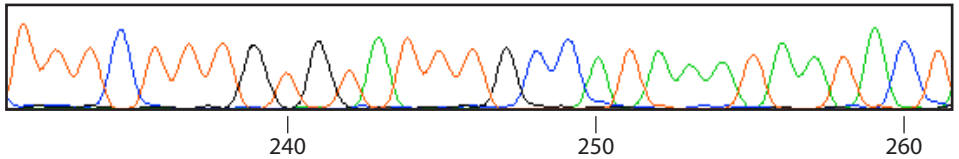

T T T C T T T G T G T A T T T G C C A T A A A T A A T A C T

Amino Acid Number	Healthy DNA Sequence	Tumour DNA Sequence	Healthy Amino acid	Tumour Amino Acid
N/A				

Healthy cell DNA

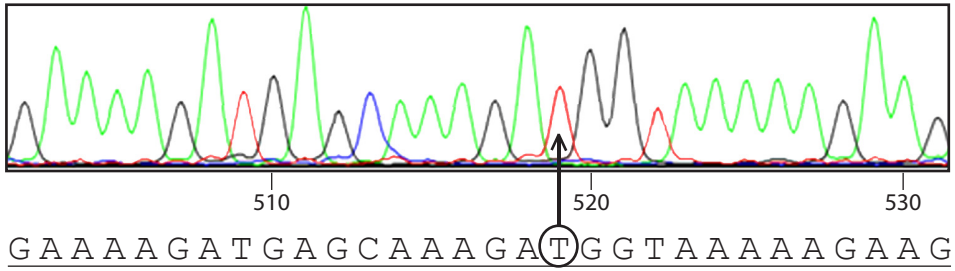

G A A A A G A T G A G C A A A G A T G G T A A A A A G A A G

Tumour cell DNA

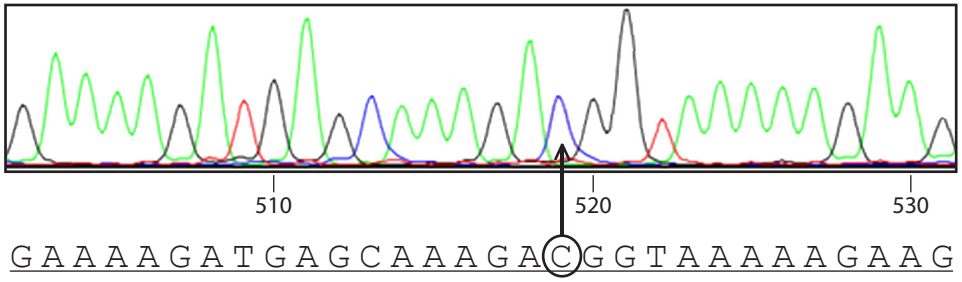

G A A A A G A T G A G C A A A G A C G G T A A A A A G A A G

Amino Acid Number	Healthy DNA Sequence	Tumour DNA Sequence	Healthy Amino acid	Tumour Amino Acid
173	GAT	GAC	Aspartic acid (D)	Aspartic acid (D)

(cc) BY-NC-ND

wellcome trust sanger institute

Can you spot a cancer mutation?

Below are traces of sequenced DNA displaying different regions of the *KRAS* gene. DNA sequence from a healthy cell is shown above that of a tumour cell. Using the key provided, write out the DNA sequence for each trace. Compare the healthy and tumour sequences. If you find a difference, circle the letter(s) that have changed and complete the table below using the banner and codon wheel provided.

Key

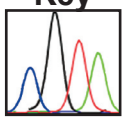

C - Cytosine
G - Guanine
T - Thymine
A - Adenine

Healthy cell DNA

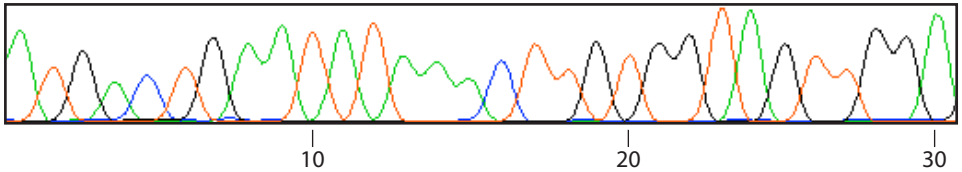

A T G A C T G A A T A T A A A C T T G T G G T A G T T G G A

Tumour cell DNA

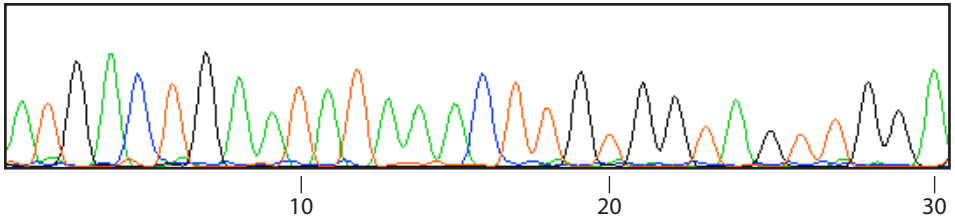

A T G A C T G A A T A T A A A C T T G T G G T A G T T G G A

Amino Acid Number	Healthy DNA Sequence	Tumour DNA Sequence	Healthy Amino acid	Tumour Amino Acid
N/A				

Healthy cell DNA

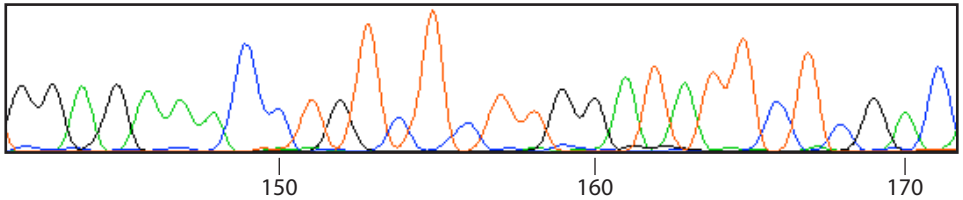

G G A G A A A C C T G T C T C T T G G A T A T T C T C G A C

Tumour cell DNA

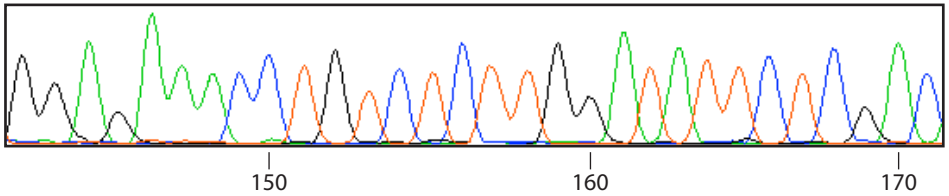

G G A G A A A C C T G T C T C T T G G A T A T T C T C G A C

Amino Acid Number	Healthy DNA Sequence	Tumour DNA Sequence	Healthy Amino acid	Tumour Amino Acid
N/A				

(cc) BY-NC-ND

wellcome trust sanger institute

Can you spot a cancer mutation?

Below are traces of sequenced DNA displaying different regions of the *KRAS* gene. DNA sequence from a healthy cell is shown above that of a tumour cell. Using the key provided, write out the DNA sequence for each trace. Compare the healthy and tumour sequences. If you find a difference, circle the letter(s) that have changed and complete the table below using the banner and codon wheel provided.

Key

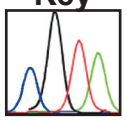

C - Cytosine
G - Guanine
T - Thymine
A - Adenine

Healthy cell DNA

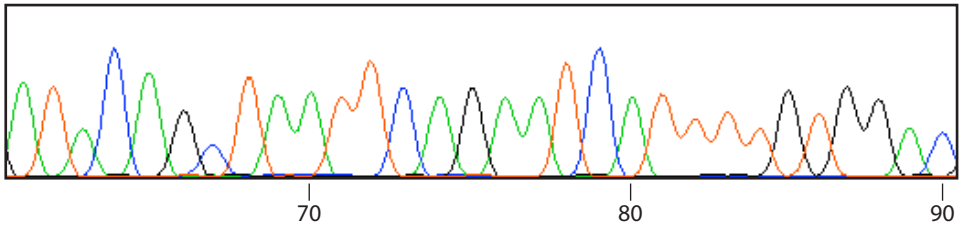

A T A C A G C T A A T T C A G A A T C A T T T T G T G G A C

Tumour cell DNA

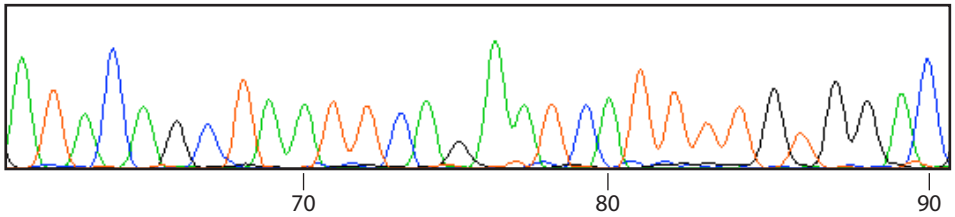

A T A C A G C T A A T T C A G A A T C A T T T T G T G G A C

Amino Acid Number	Healthy DNA Sequence	Tumour DNA Sequence	Healthy Amino acid	Tumour Amino Acid
N/A				

Healthy cell DNA

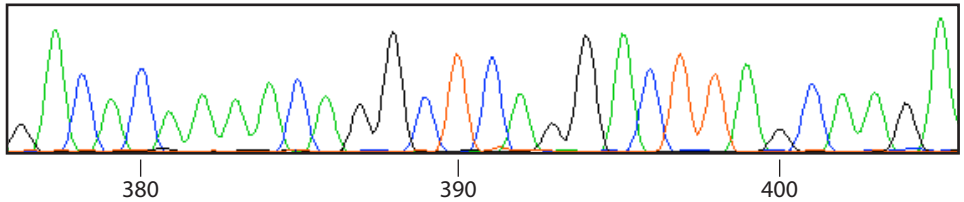

G A C A C A A A A C A G G C T C A G G A C T T A G C A A G A

Tumour cell DNA

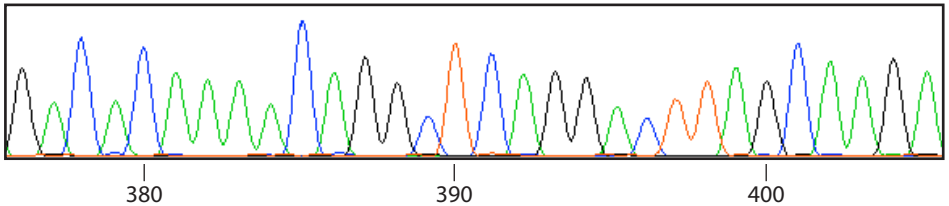

G A C A C A A A A C A G G C T C A G G A C T T A G C A A G A

Amino Acid Number	Healthy DNA Sequence	Tumour DNA Sequence	Healthy Amino acid	Tumour Amino Acid
N/A				

(cc) BY-NC-ND

wellcome trust sanger institute

Can you spot a cancer mutation?

Below are traces of sequenced DNA displaying different regions of the *KRAS* gene. DNA sequence from a healthy cell is shown above that of a tumour cell. Using the key provided, write out the DNA sequence for each trace. Compare the healthy and tumour sequences. If you find a difference, circle the letter(s) that have changed and complete the table below using the banner and codon wheel provided.

Key

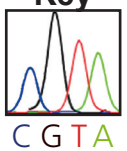

C - Cytosine
G - Guanine
T - Thymine
A - Adenine

Healthy cell DNA

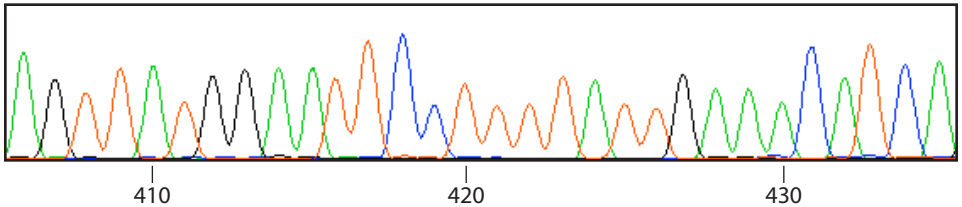

A G T T A T G G A A T T C C T T T T A T T G A A A C A T C A

Tumour cell DNA

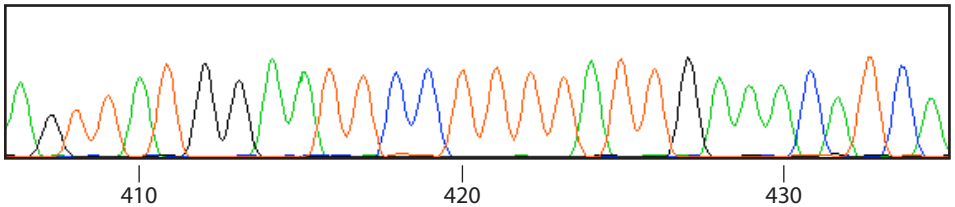

A G T T A T G G A A T T C C T T T T A T T G A A A C A T C A

Amino Acid Number	Healthy DNA Sequence	Tumour DNA Sequence	Healthy Amino acid	Tumour Amino Acid
N/A				

Healthy cell DNA

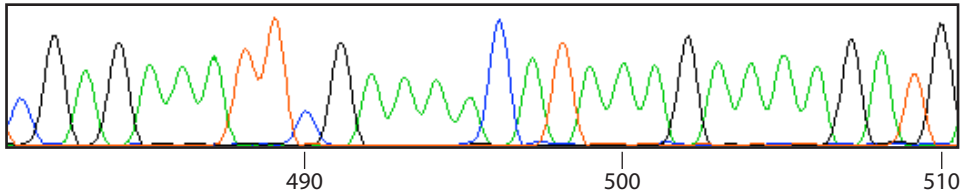

C G A G A A A T T C G A A A A C A T A A A G A A A A G A T G

Tumour cell DNA

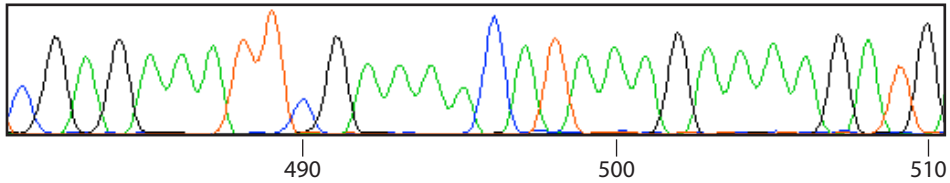

C G A G A A A T T C G A A A A C A T A A A G A A A A G A T G

Amino Acid Number	Healthy DNA Sequence	Tumour DNA Sequence	Healthy Amino acid	Tumour Amino Acid
N/A				

(cc) BY-NC-ND

wellcome trust sanger institute

Can you spot a cancer mutation?

Below are traces of sequenced DNA displaying different regions of the *KRAS* gene. DNA sequence from a healthy cell is shown above that of a tumour cell. Using the key provided, write out the DNA sequence for each trace. Compare the healthy and tumour sequences. If you find a difference, circle the letter(s) that have changed and complete the table below using the banner and codon wheel provided.

Key

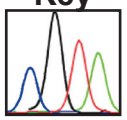

C - Cytosine
G - Guanine
T - Thymine
A - Adenine

Healthy cell DNA

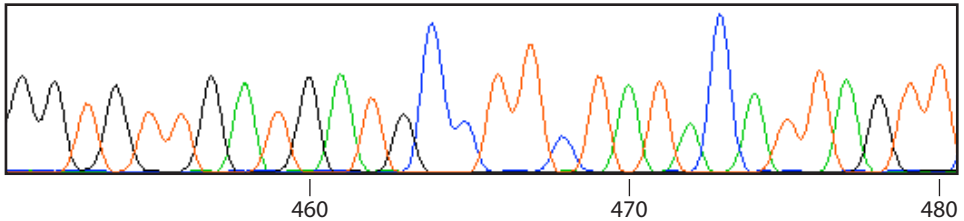

G G T G T T G A T G A T G C C T T C T A T A C A T T A G T T

Tumour cell DNA

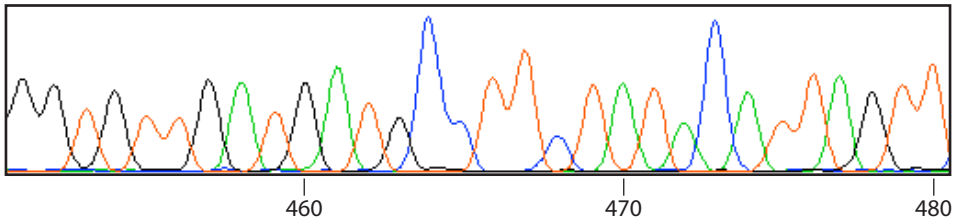

G G T G T T G A T G A T G C C T T C T A T A C A T T A G T T

Amino Acid Number	Healthy DNA Sequence	Tumour DNA Sequence	Healthy Amino acid	Tumour Amino Acid
N/A				

Healthy cell DNA

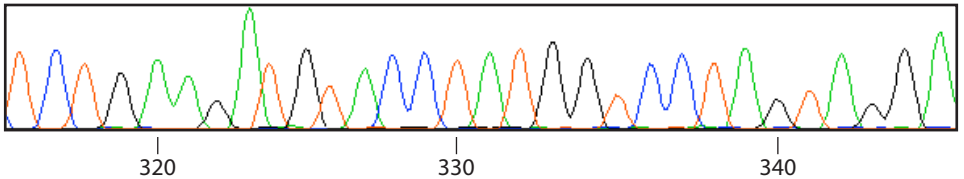

T C T G A A G A T G T A C C T A T G G T C C T A G T A G G A

Tumour cell DNA

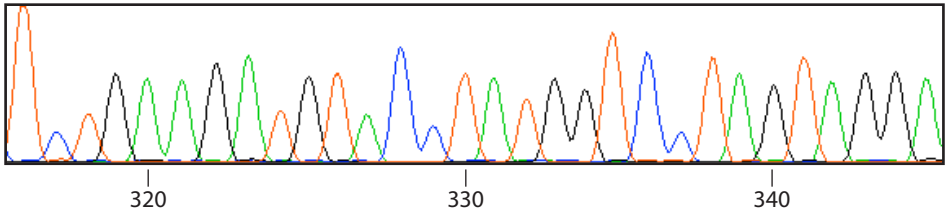

T C T G A A G A T G T A C C T A T G G T C C T A G T A G G A

Amino Acid Number	Healthy DNA Sequence	Tumour DNA Sequence	Healthy Amino acid	Tumour Amino Acid
N/A				

(cc) BY-NC-ND

wellcome trust sanger institute

Can you spot a cancer mutation?

Below are traces of sequenced DNA displaying different regions of the *KRAS* gene. DNA sequence from a healthy cell is shown above that of a tumour cell. Using the key provided, write out the DNA sequence for each trace. Compare the healthy and tumour sequences. If you find a difference, circle the letter(s) that have changed and complete the table below using the banner and codon wheel provided.

Key

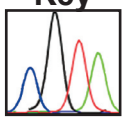

C - Cytosine
G - Guanine
T - Thymine
A - Adenine

Healthy cell DNA

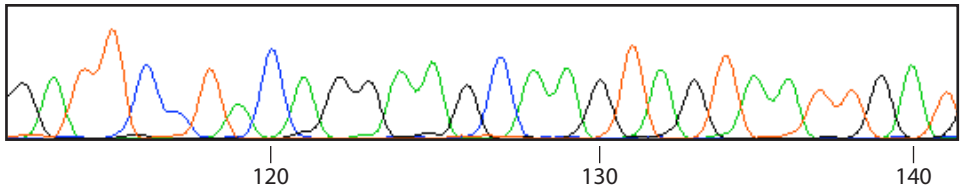

G A T T C C T A C A G G A A G C A A G T A G T A A T T G A T

Tumour cell DNA

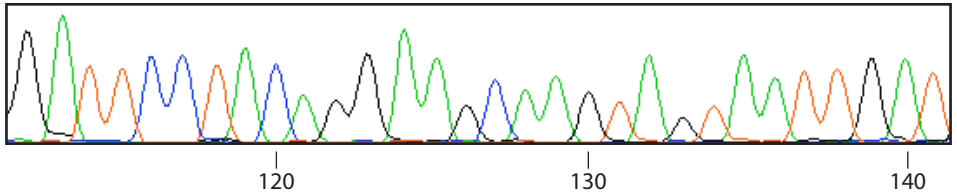

G A T T C C T A C A G G A A G C A A G T A G T A A T T G A T

Amino Acid Number	Healthy DNA Sequence	Tumour DNA Sequence	Healthy Amino acid	Tumour Amino Acid
N/A				

Healthy cell DNA

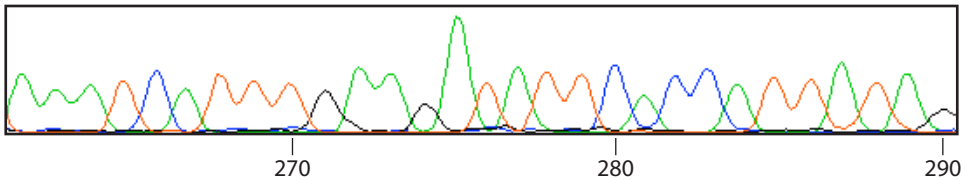

A A A T C A T T T G A A G A T A T T C A C C A T T A T A G

Tumour cell DNA

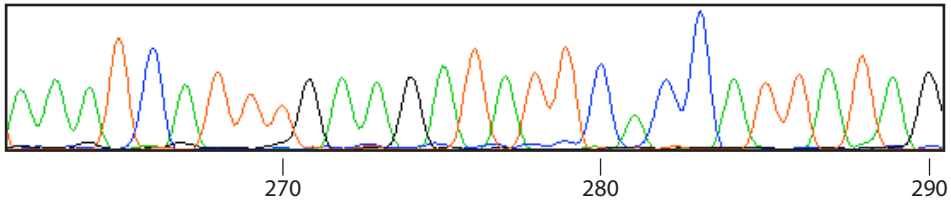

A A A T C A T T T G A A G A T A T T C A C C A T T A T A G

Amino Acid Number	Healthy DNA Sequence	Tumour DNA Sequence	Healthy Amino acid	Tumour Amino Acid
N/A				

(cc) BY-NC-ND

wellcome trust sanger institute